Student Worksheet **LSM 3.3-1**

The Light Reactions

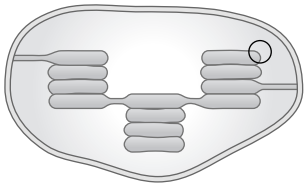

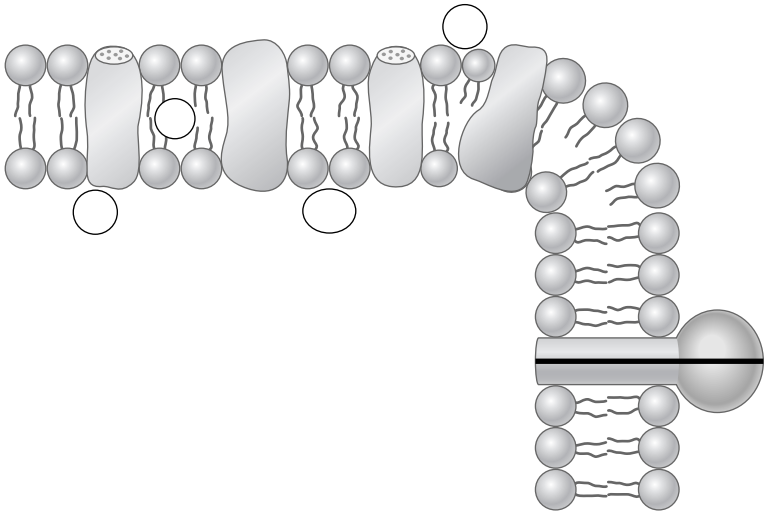

Label the major structures of the chloroplast. Label the molecules involved in the light reactions of photosynthesis.

Copyright © 2003 Nelson

The Light Reactions, Solution

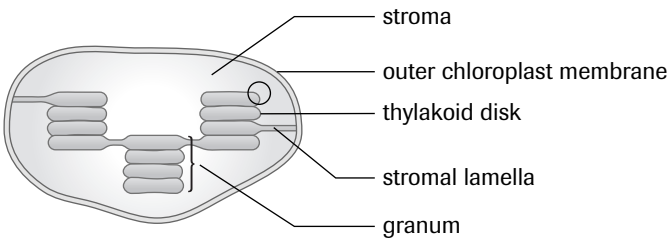

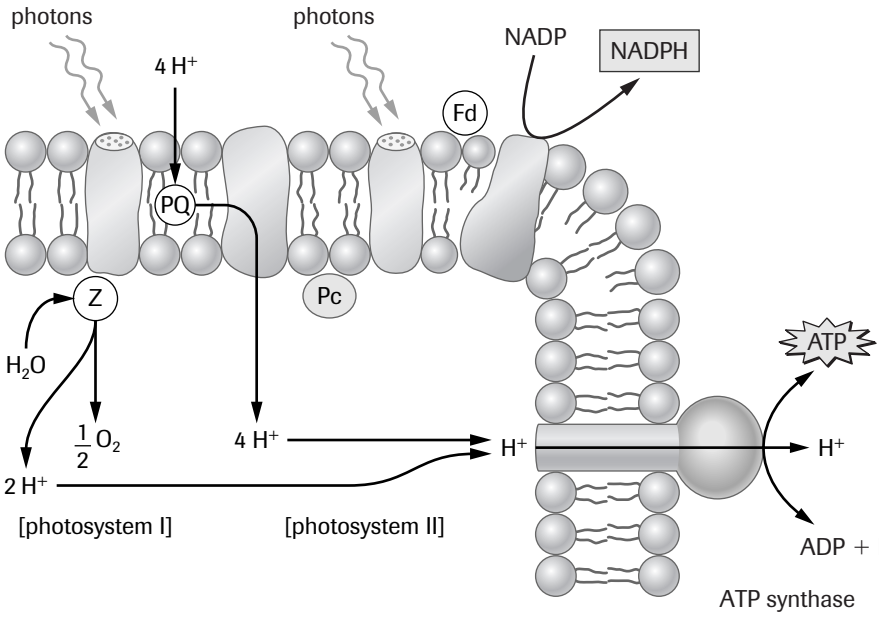

Label the major structures of the chloroplast. Label the molecules involved in the light reactions of photosynthesis.

Copyright © 2003 Nelson